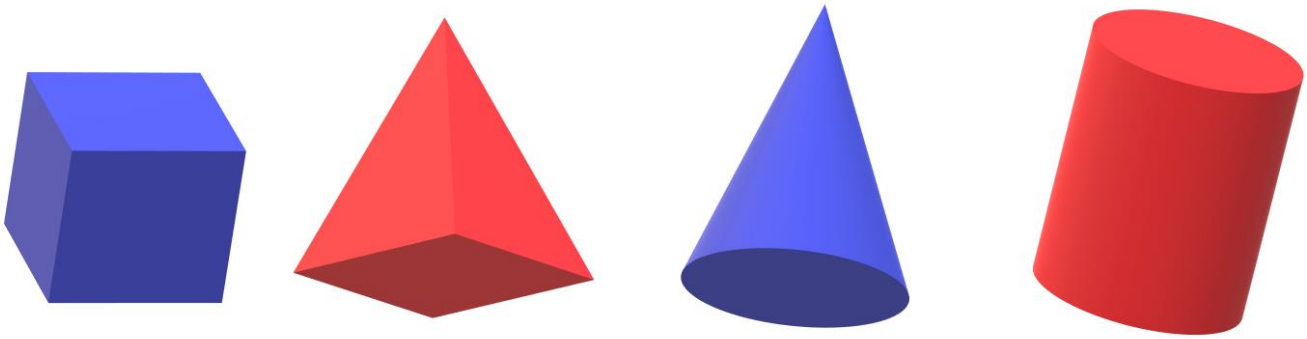

What 2D shapes can you see?
How many 2D shapes can you see in each one?

Shape	Name	Flat Faces	Curved Faces
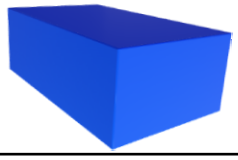			
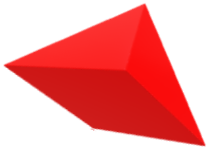			
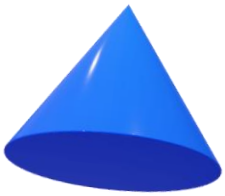			
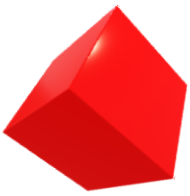			

Shape	Name	Faces	Edges
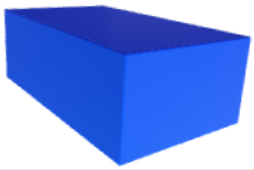			
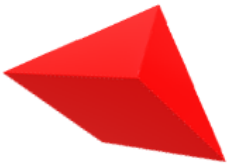			
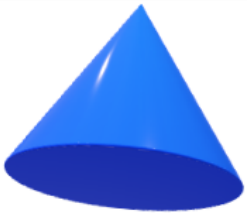			
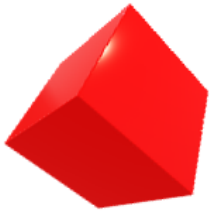			