Fraction	Bar Model	Words
1/2	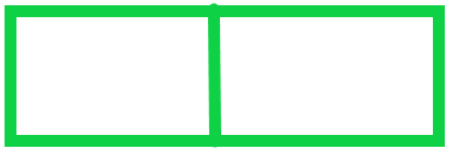	
	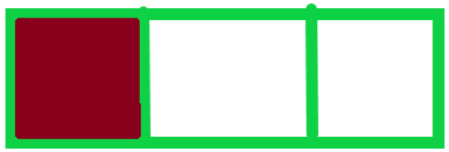	
	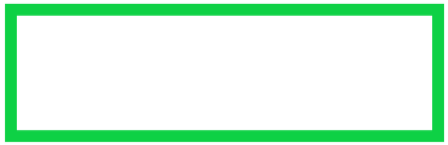	one quarter
	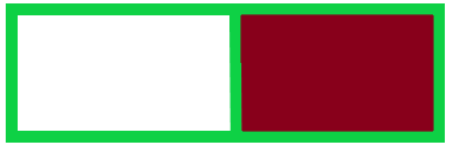	

Fraction	Bar Model	Words
1/4	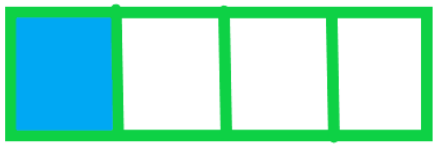	one quarter
	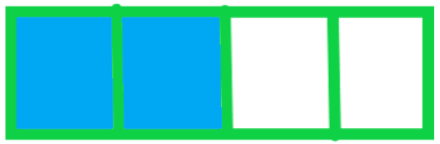	
	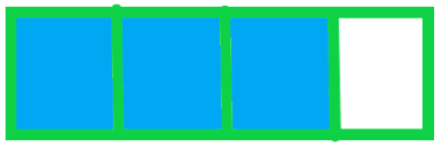	
	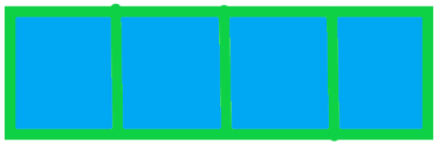	one whole

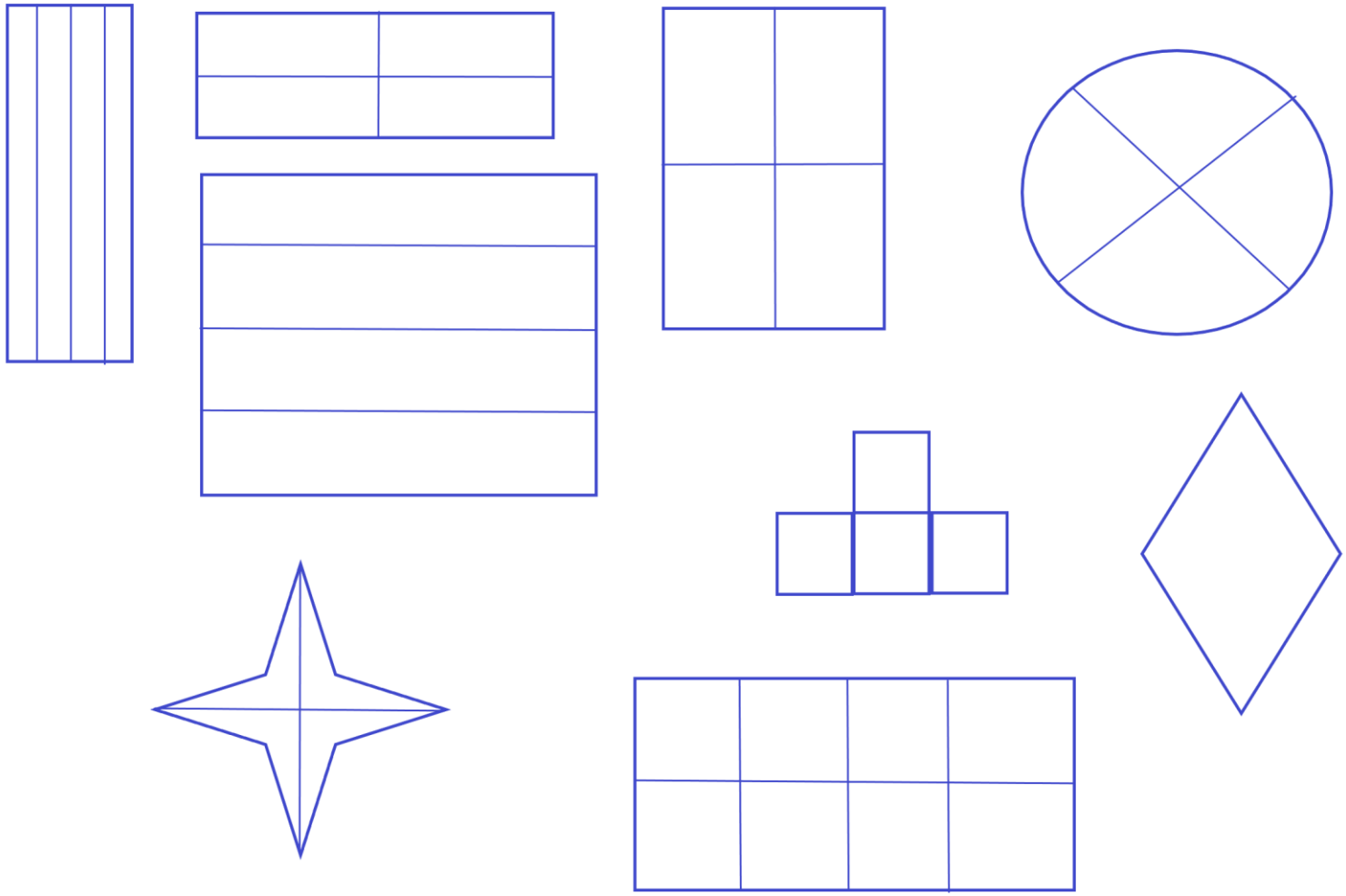

Shade in 3/4 of these shapes