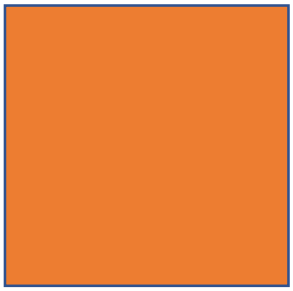

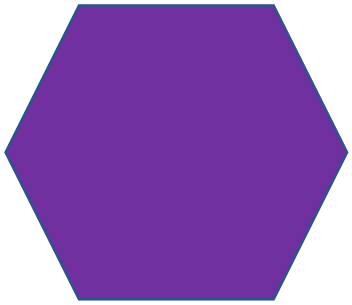

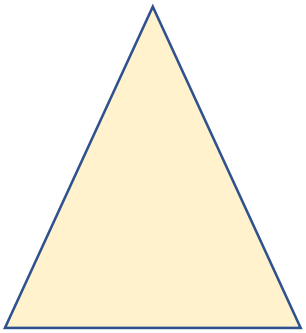

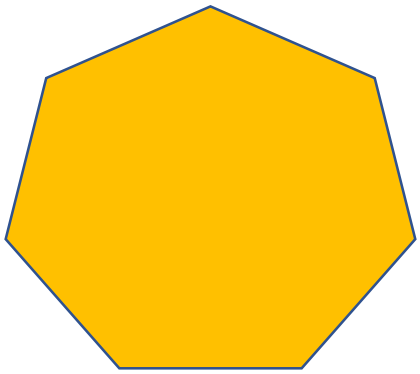

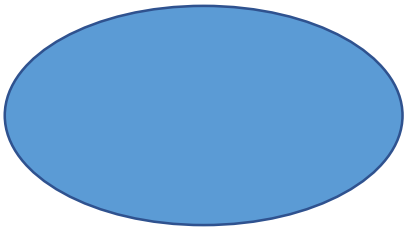

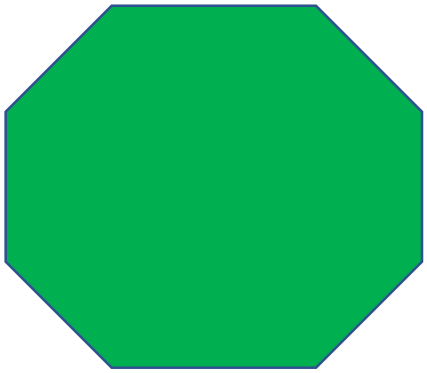

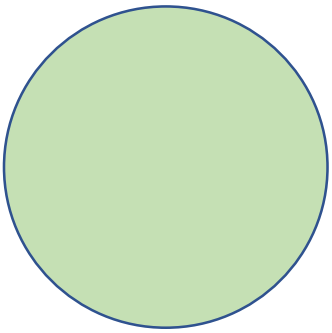

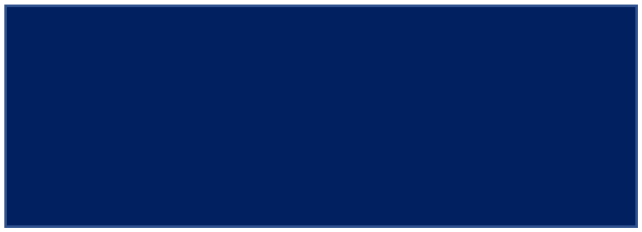

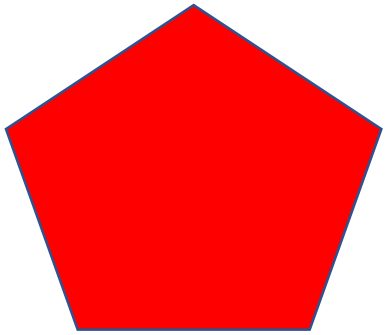

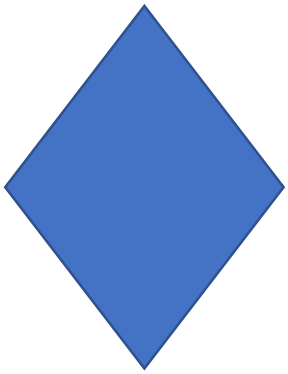

2-D Shapes

2-D shapes are flat. 2D means 2 dimensional. It has length and width but no thickness.
Can you match the names to the shapes ?
Cut out the names and match them up.

Rhombus

Square

Triangle

Hexagon

Octagon

Rectangle

Pentagon

Circle

Oval

Heptagon

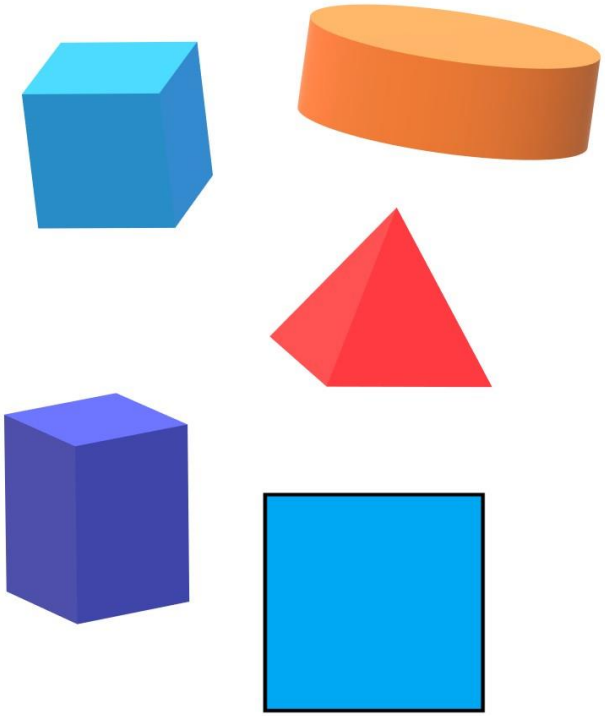

Which is the odd one out?
Why do you think that?

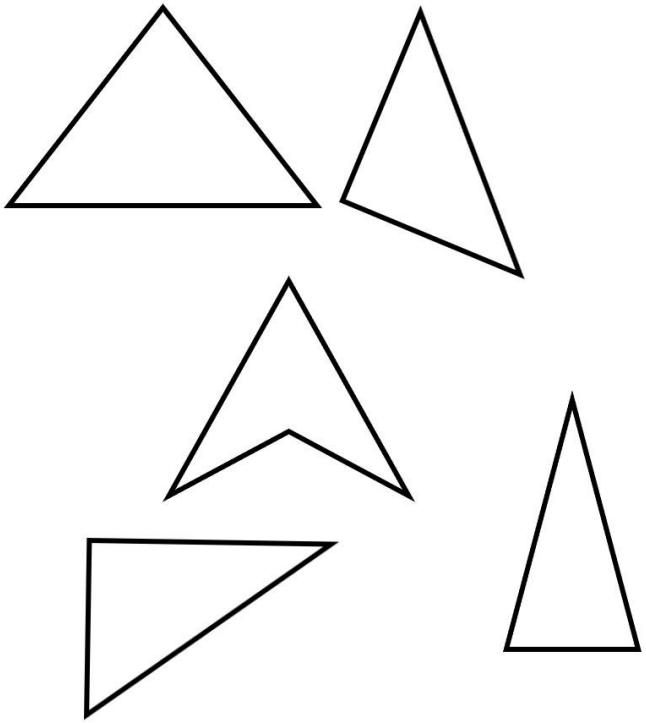

Which is the odd one out?
Why do you think that?

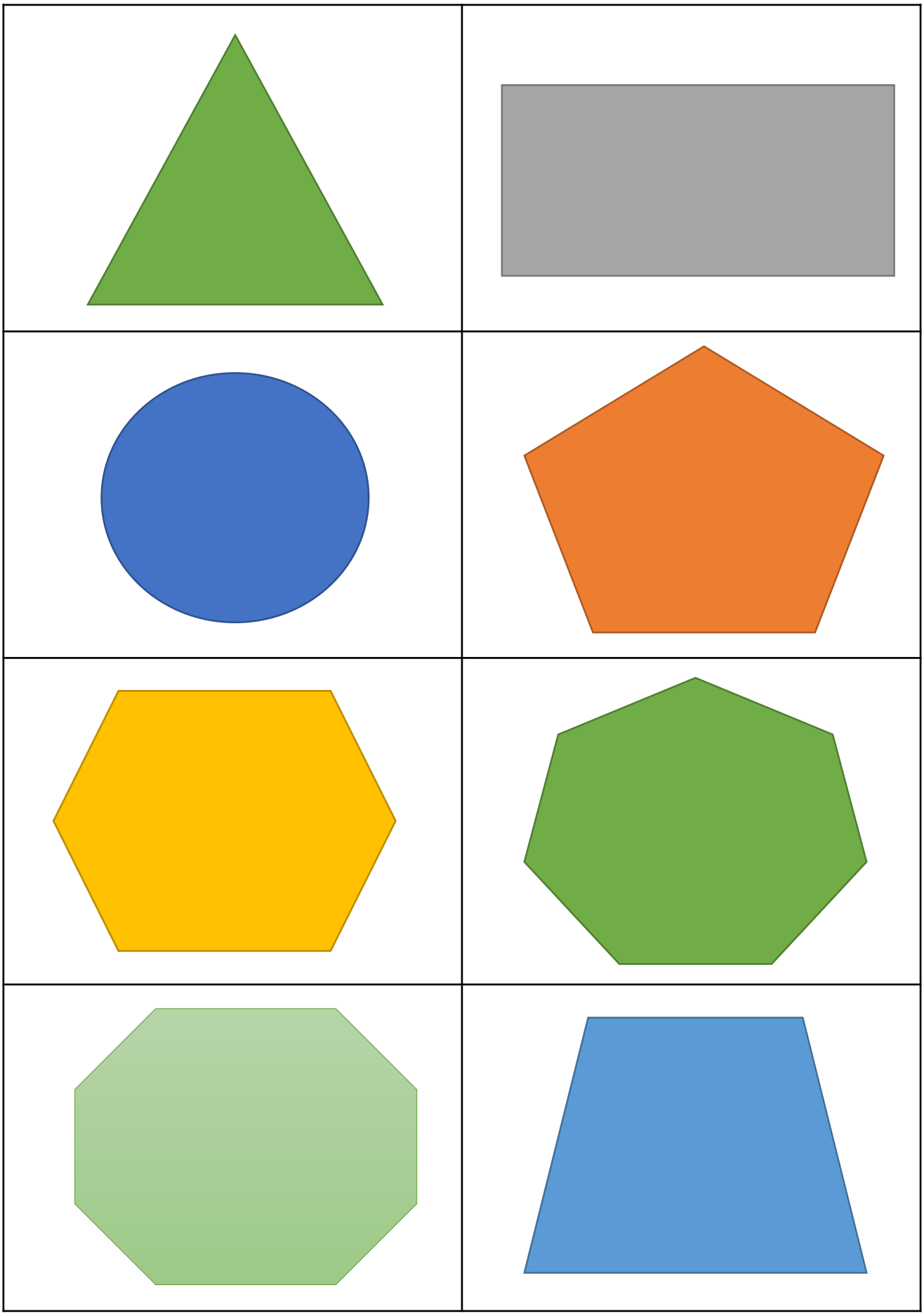

Cut out these shapes and put them in order based upon the number of sides.

If you need some graph or dotty paper then pop along to MathSphere for Free Graph Paper. Here is the link http://www.mathsphere.co.uk/resources/MathSphereFreeGraphPaper.htm